AV2 NONFICTION Activities

Meet the Plesiosaur

Follow the instructions to complete the activity.

NAME

DATE

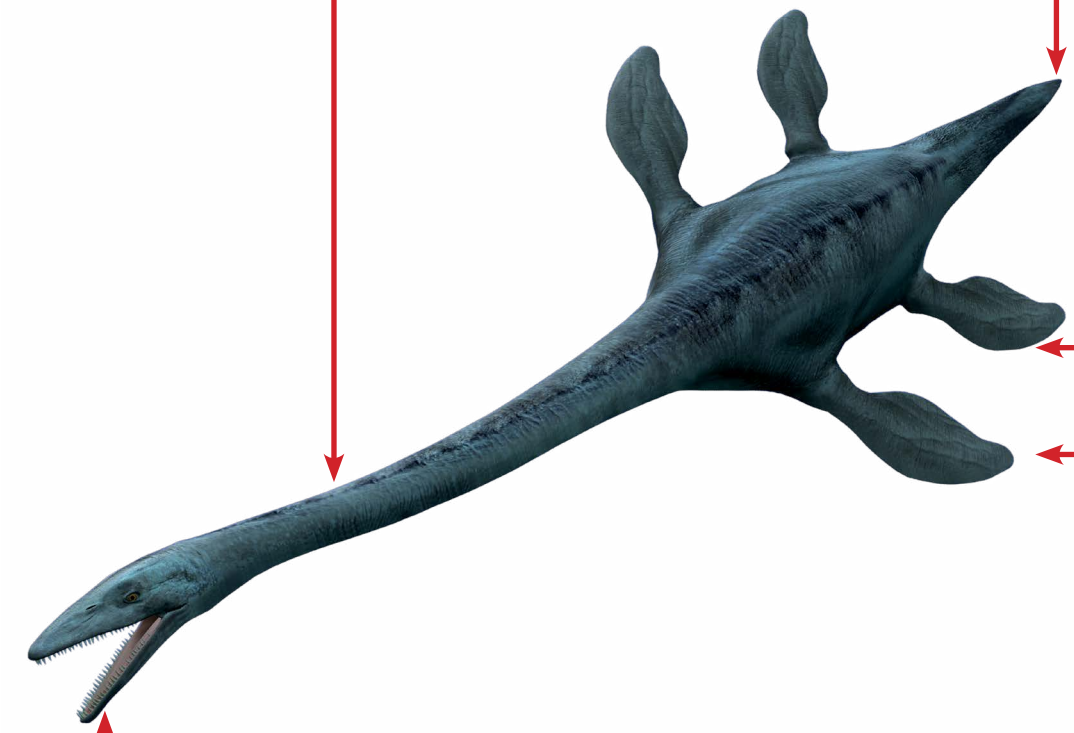

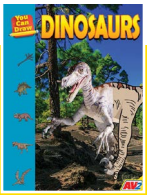

Using the space provided, label each part of the plesiosaur below. Then, write a short sentence or two describing each part. Check your answers on pages 6 and 7 of the book.

You Can Draw Dinosaurs

Reference: Pages 6-7

LIGHTBOX LEARNING

©2021 Lightbox Learning. All rights reserved.
www.openlightbox.com

AV2 NONFICTION Activities

Meet the Pterosaur

Follow the instructions to complete the activity.

NAME

DATE

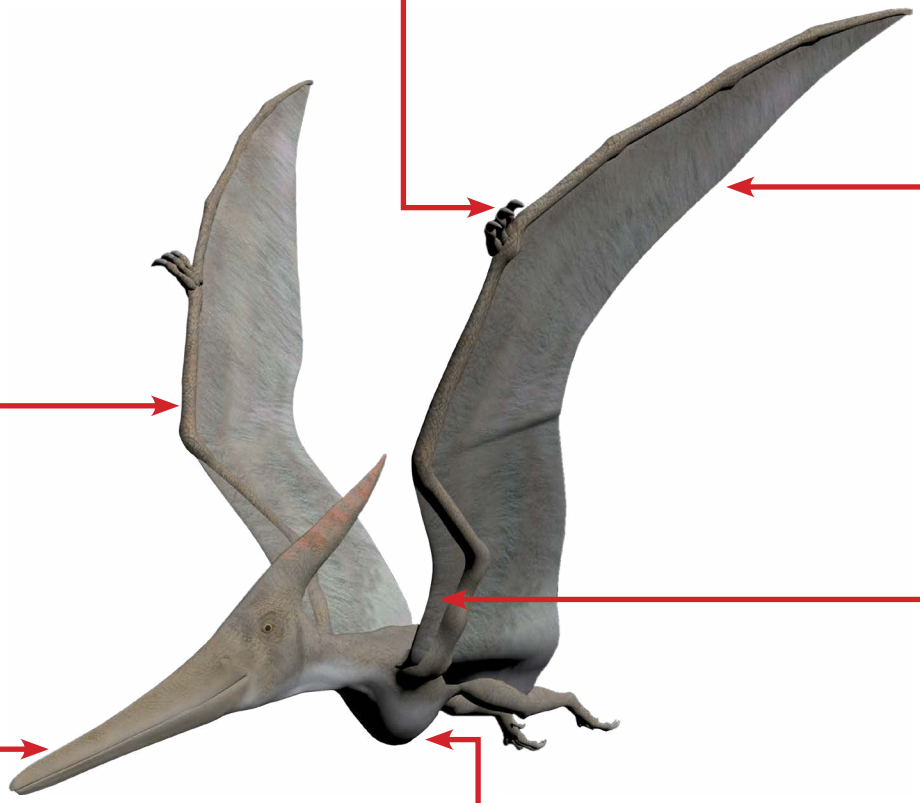

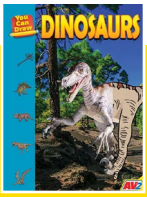

Using the space provided, label each part of the pterosaur below. Then, write a short sentence or two describing each part. Check your answers on pages 10 and 11 of the book.

You Can Draw Dinosaurs

Reference: Pages 10-11

LIGHTBOX LEARNING

©2021 Lightbox Learning. All rights reserved.
www.openlightbox.com

AV2 NONFICTION Activities

Meet the Stegosaurus

Follow the instructions to complete the activity.

NAME

DATE

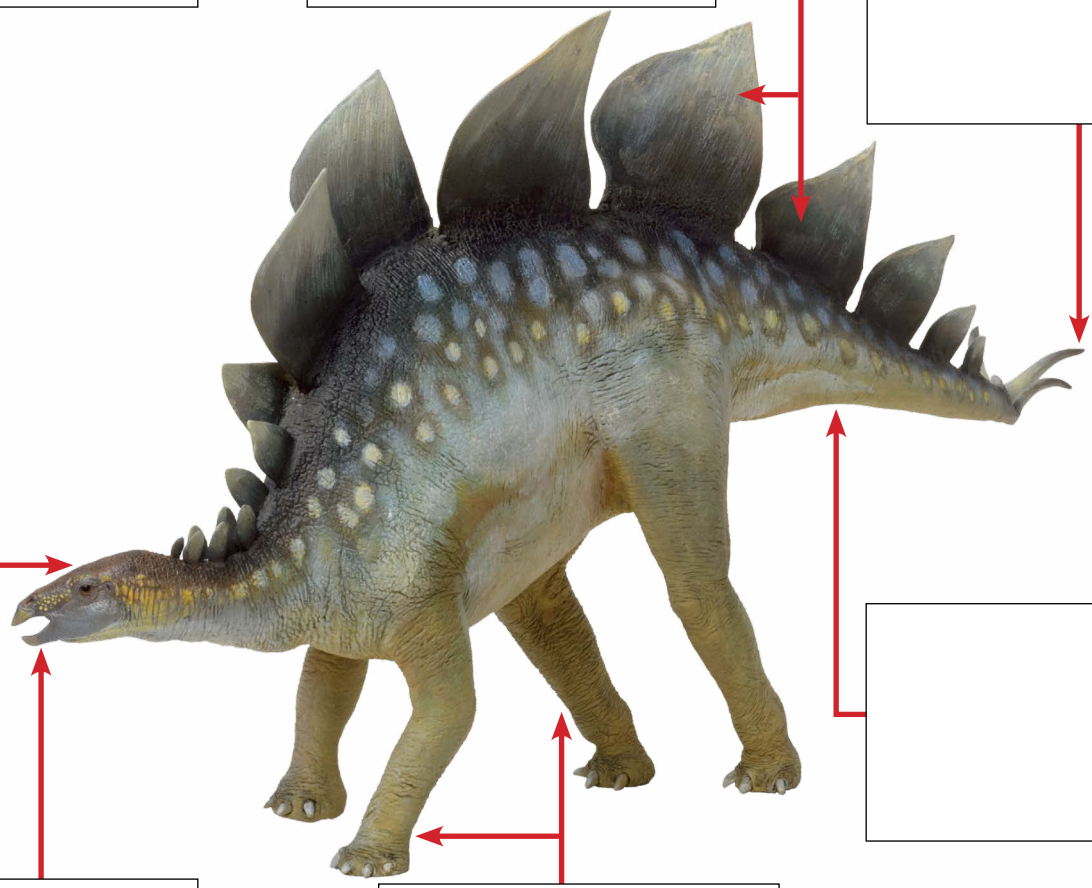

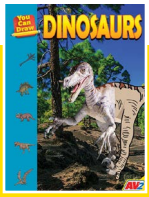

Using the space provided, label each part of the *Stegosaurus* below. Then, write a short sentence or two describing each part. Check your answers on pages 14 and 15 of the book.

You Can Draw Dinosaurs

Reference: Pages 14-15

LIGHTBOX LEARNING

©2021 Lightbox Learning. All rights reserved.
www.openlightbox.com

AV2 NONFICTION Activities

Meet the Triceratops

Follow the instructions to complete the activity.

NAME

DATE

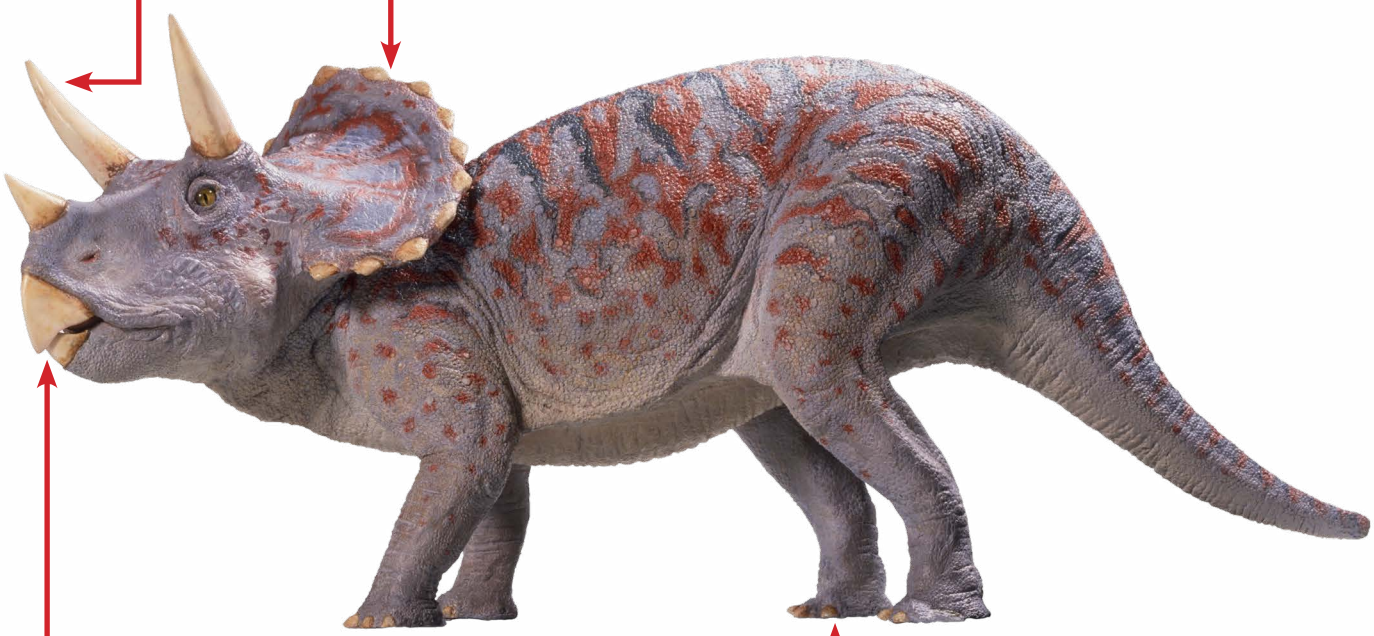

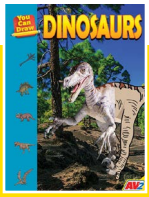

Using the space provided, label each part of the *Triceratops* below. Then, write a short sentence or two describing each part. Check your answers on pages 18 and 19 of the book.

You Can Draw Dinosaurs

Reference: Pages 18-19

LIGHTBOX LEARNING

©2021 Lightbox Learning. All rights reserved.
www.openlightbox.com

AV2 NONFICTION Activities

Meet the Tyrannosaurus Rex

Follow the instructions to complete the activity.

NAME

DATE

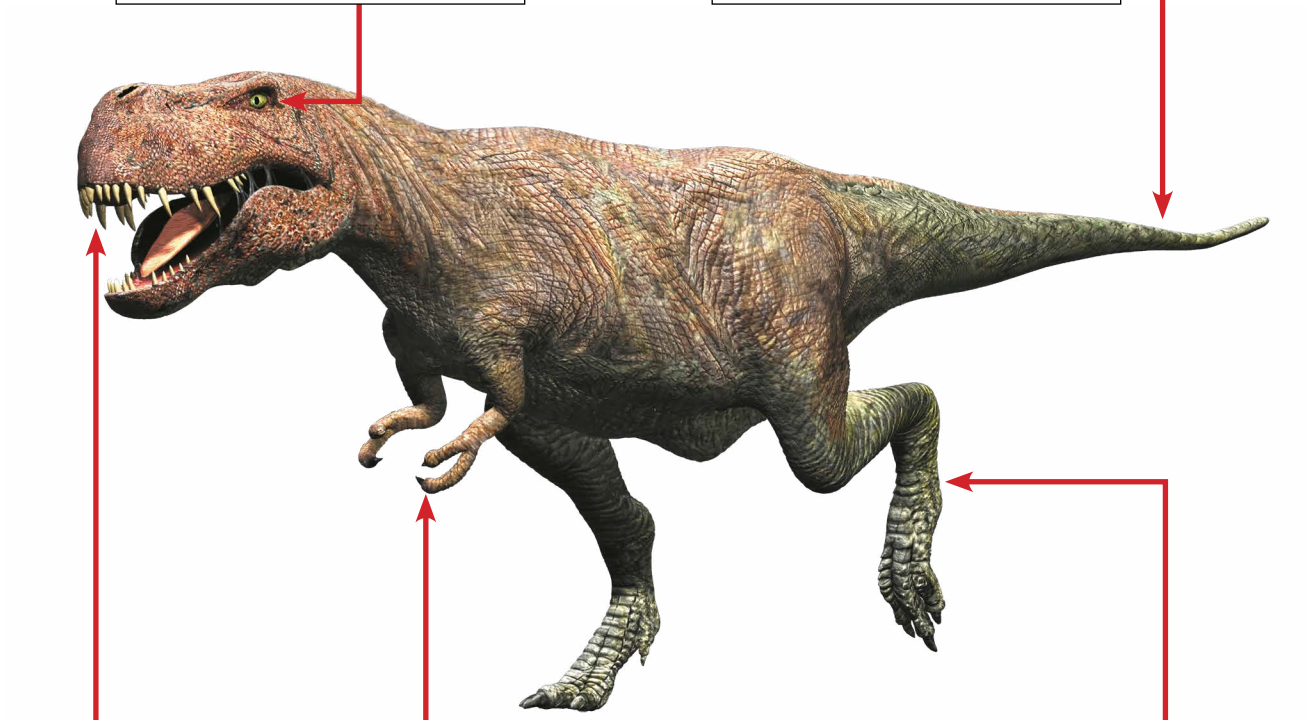

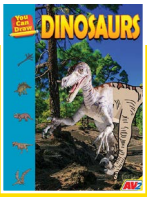

Using the space provided, label each part of the *Tyrannosaurus rex* below. Then, write a short sentence or two describing each part. Check your answers on pages 22 and 23 of the book.

You Can Draw Dinosaurs

Reference: Pages 22-23

LIGHTBOX LEARNING

©2021 Lightbox Learning. All rights reserved.
www.openlightbox.com

AV2 NONFICTION Activities

Meet the Velociraptor

Follow the instructions to complete the activity.

NAME

DATE

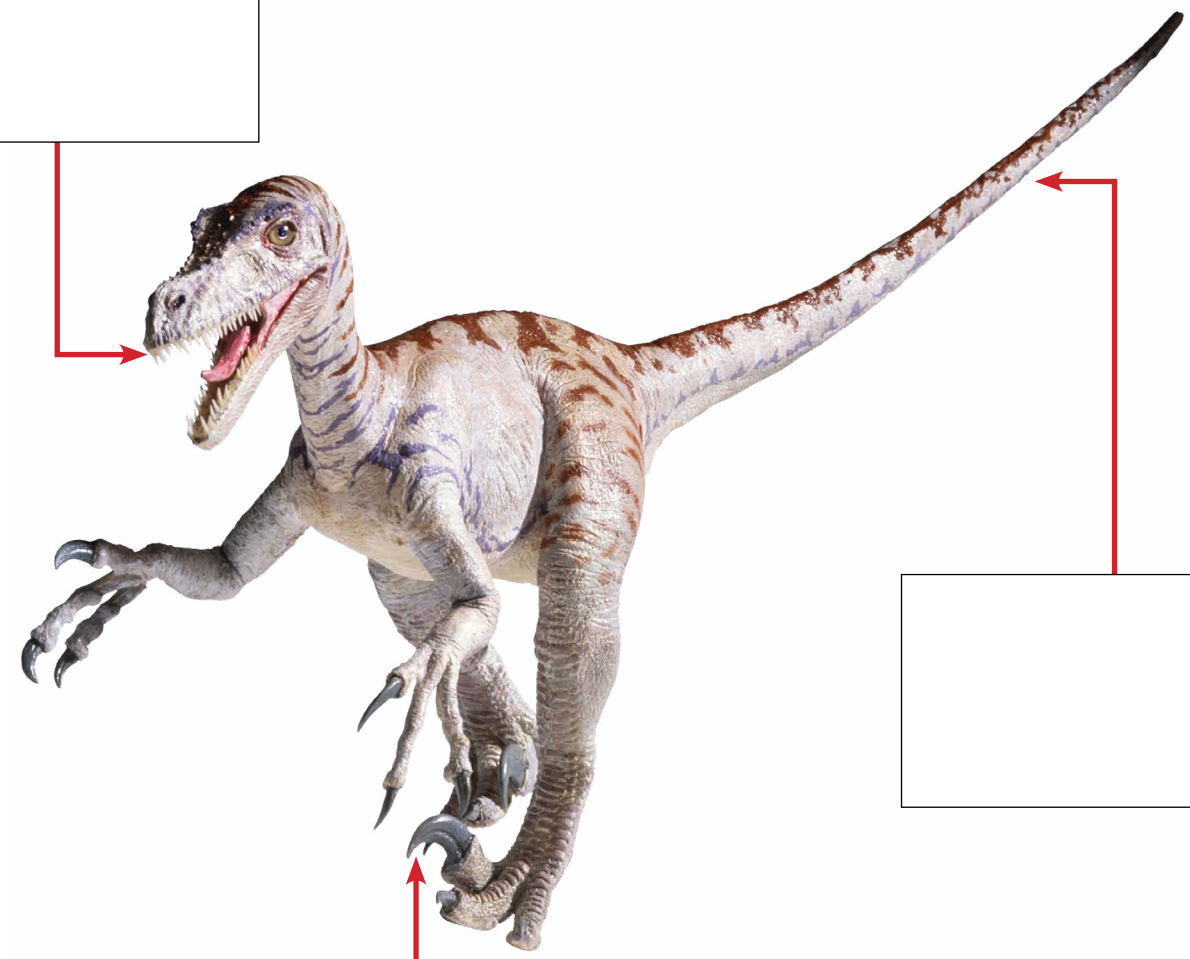

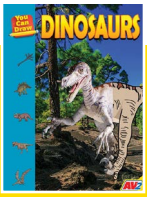

Using the space provided, label each part of the *Velociraptor* below. Then, write a short sentence or two describing each part. Check your answers on pages 26 and 27 of the book.

You Can Draw Dinosaurs

Reference: Pages 26-27

LIGHTBOX LEARNING

©2021 Lightbox Learning. All rights reserved.
www.openlightbox.com

AV2 NONFICTION Activities

Quiz

Test your knowledge by answering these quiz questions.

NAME

DATE

1 What animal's jaw is thought to have produced the strongest bite ever?

2 How wide could the largest Pterosaur's wings be?

3 How long ago did the Stegosaurus live?

4 How long could a Triceratops' horns grow?

5 What does Tyrannosaurus rex mean?

6 How tall were most Velociraptors?

7 When did dinosaurs become extinct on Earth?

8 How many fingers did a Pterosaur have?

9 What does Triceratops mean in Latin?

10 Approximately how fast could a Velociraptor run?

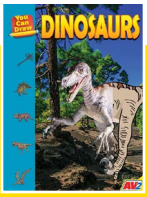

LIGHTBOX LEARNING
©2021 Lightbox Learning. All rights reserved.
www.openlightbox.com

AV2 NONFICTION Activities

Key Words Match-Up

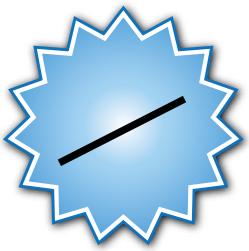

Write the words from the list below in the box above the correct definition for each word.

NAME

DATE

KEY WORDS

adaptations	**plates**
fins	**prey**
flexible	**retractable claw**
fossil	**spikes**
hollow	**spine**

Your Score is

%

1. _____
the flat parts of a water animal that are used to steer and balance

2. _____
adjustments to different conditions or environment

3. _____
empty inside

4. _____
the rocklike remains of an ancient animal or plant

5. _____
able to bend easily without breaking

6. _____
thin and flat part of an animal's body

7. _____
thin, pointed pieces of metal, wood, or another rigid material

8. _____
a claw that can be pulled back into the body when not in use

9. _____
an animal that is hunted and killed by another animal for food

10. _____
the line of bones down the center of the back

LIGHTBOX LEARNING

©2021 Lightbox Learning. All rights reserved.
www.openlightbox.com