AV2 NONFICTION Activities

Map Activity

Follow the instructions to complete the activity.

NAME

DATE

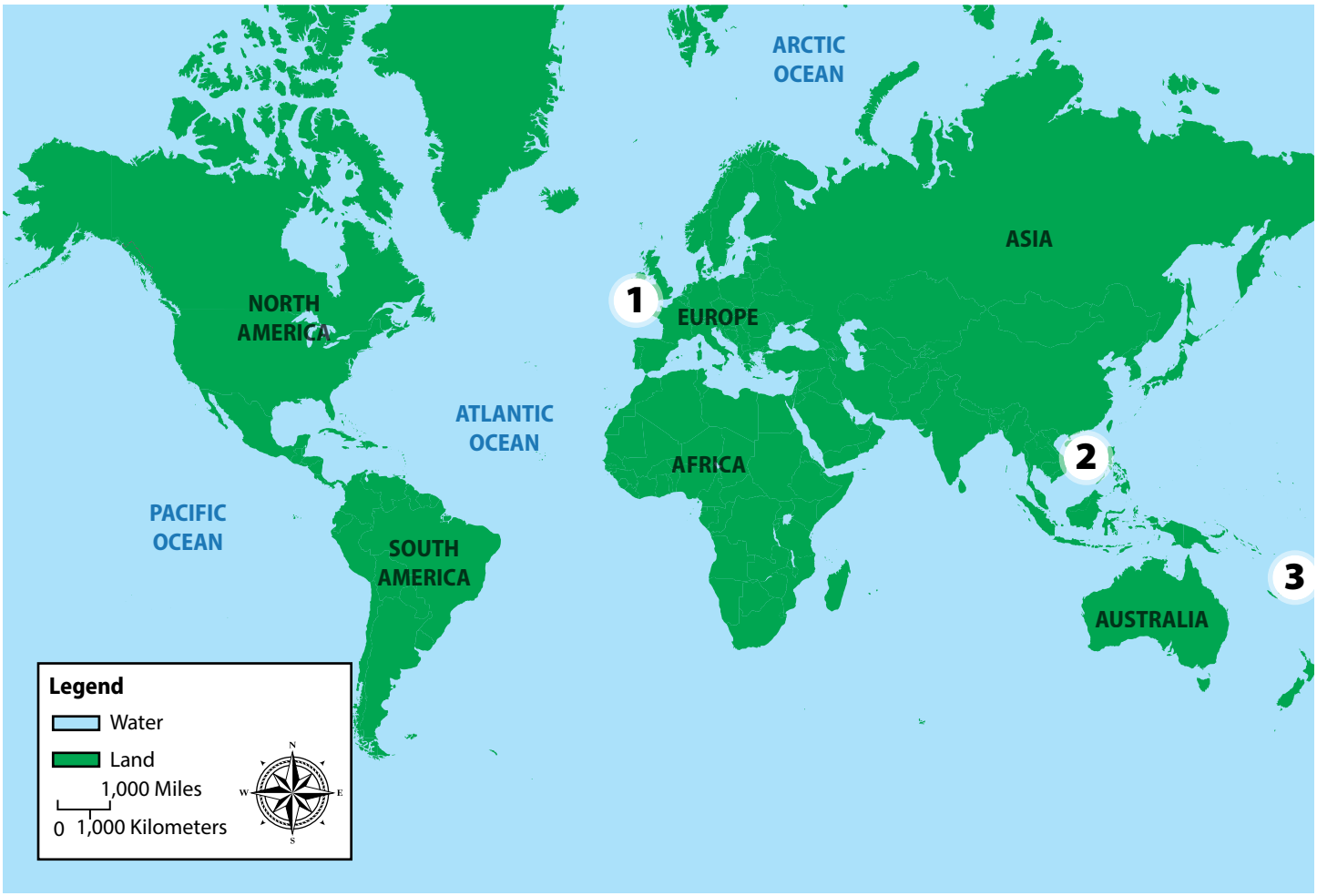

Using the information on page 21 of the book, name the country that matches the number on the map and the type of tracking that is used in each location. Put your answers in the boxes below.

	Country	Type of Tracking
1		
2		
3		

LIGHTBOX LEARNING

©2020 Lightbox Learning. All rights reserved.

www.openlightbox.com